Division

Name: _____

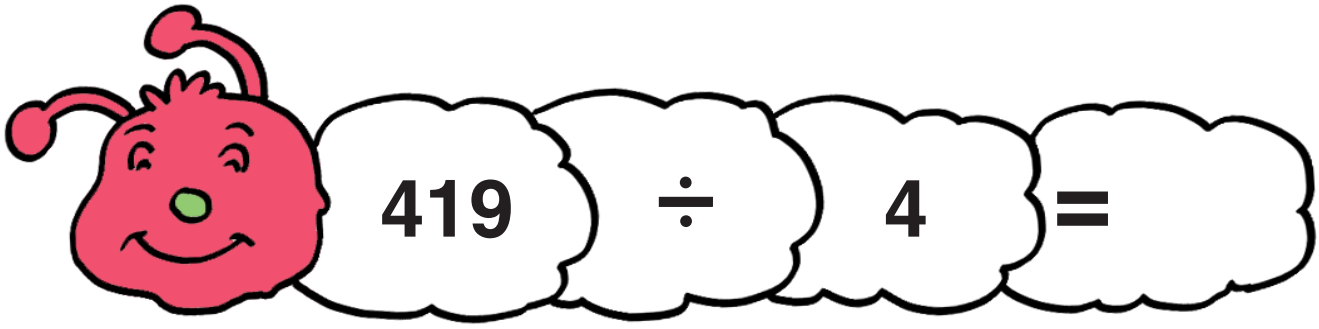

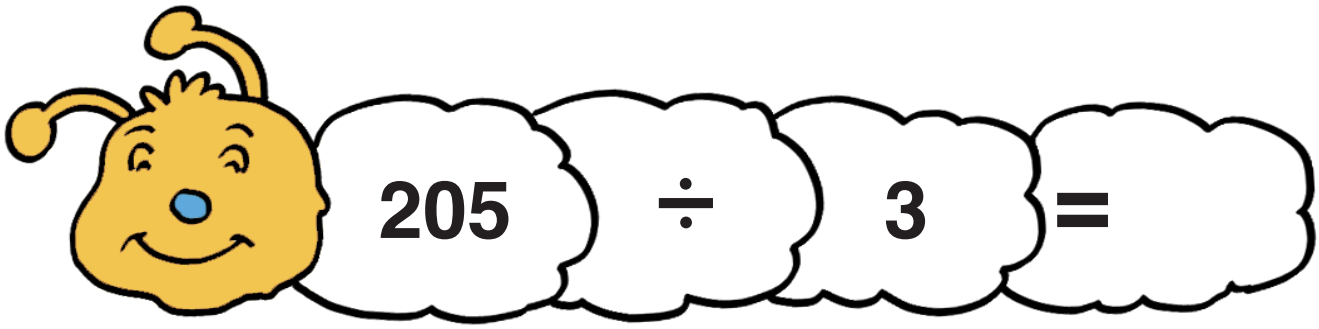

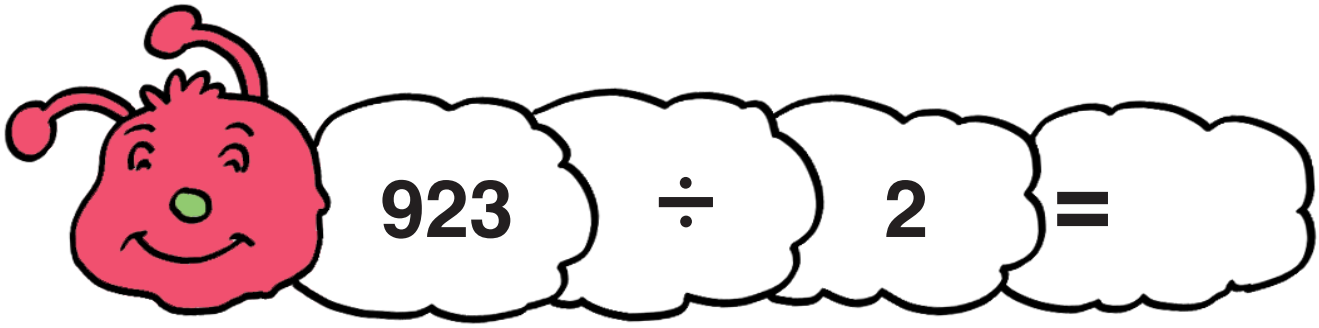

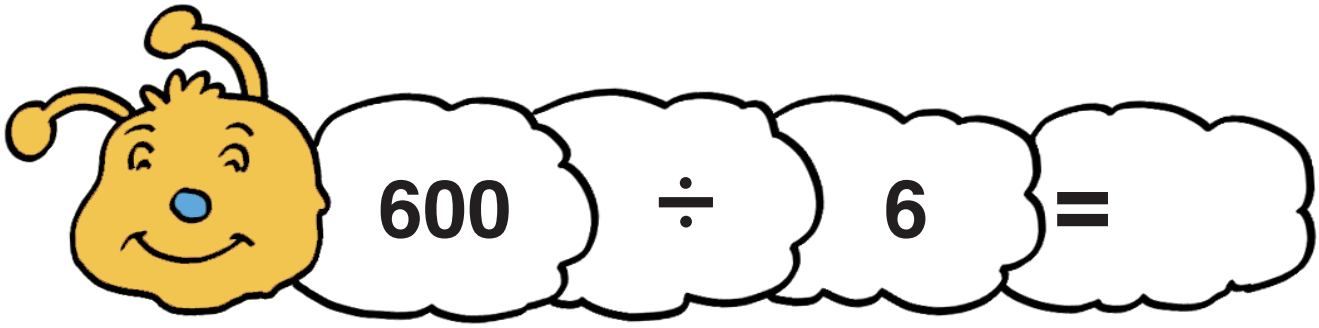

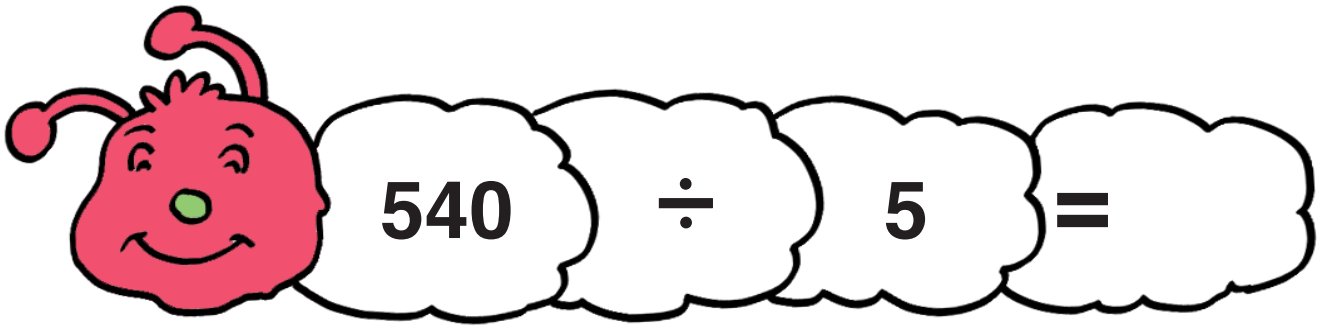

Find the answers for the divisions.

© 2020 Edkonnect