Let's Count

Name: _____

Count the number of respective coins.

Penny	Quarter	Dime	Nickel
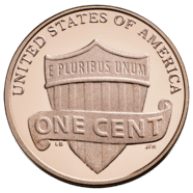	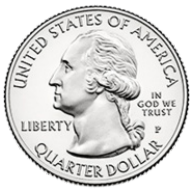	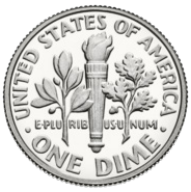	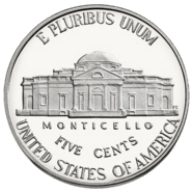
How many?	How many?	How many?	How many?
_____	_____	_____	_____

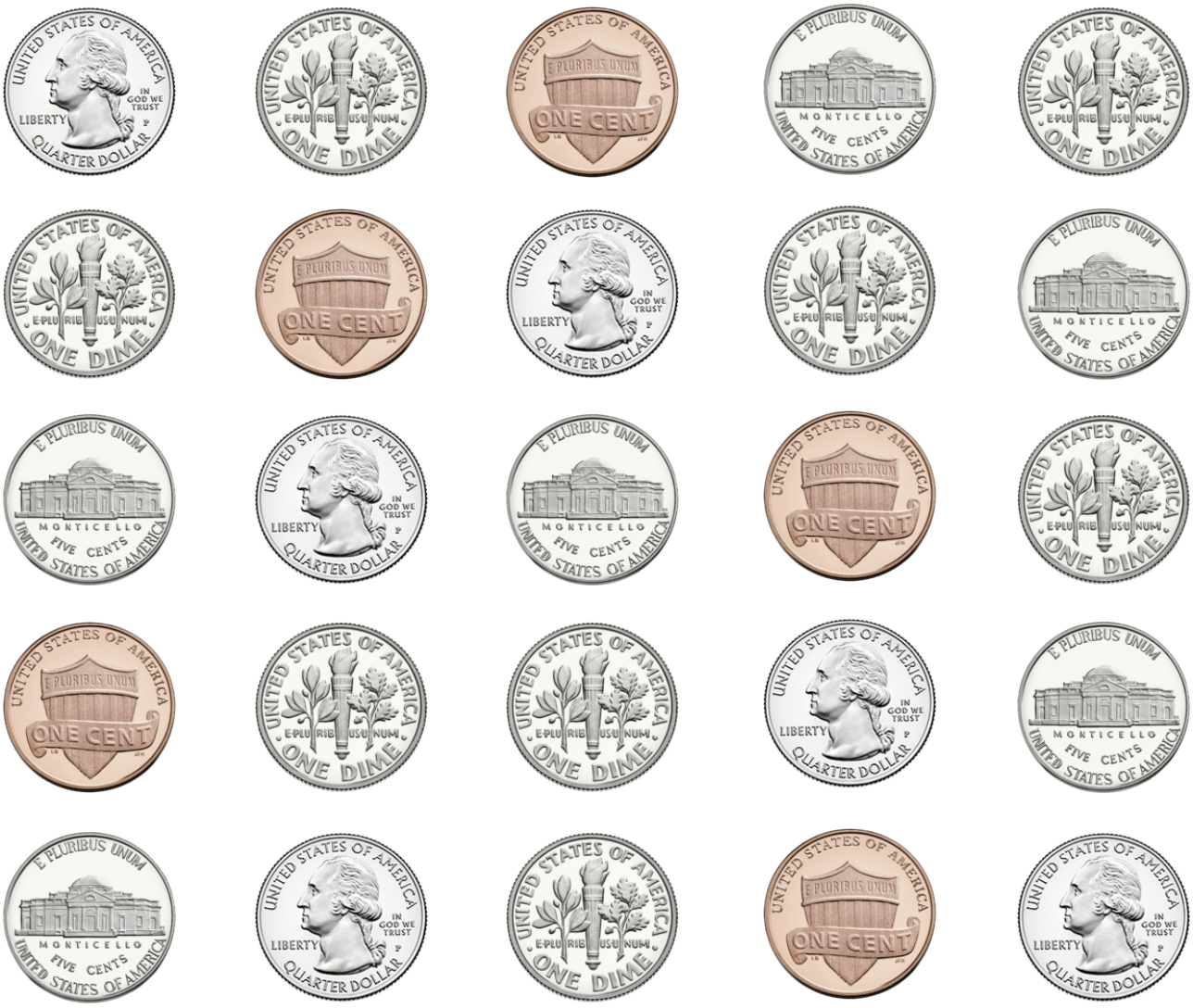