Subtract and Match

Name: _____

Subtract and draw lines to match the correct number of apples.

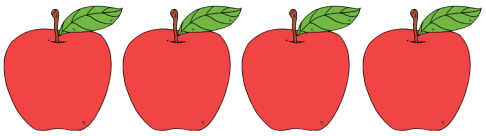 4 – 1=	•	•	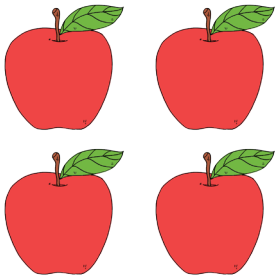
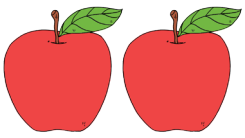 2 – 1=	•	•	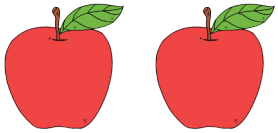
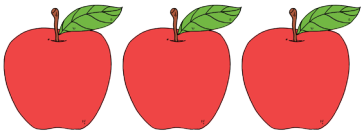 3 – 1=	•	•	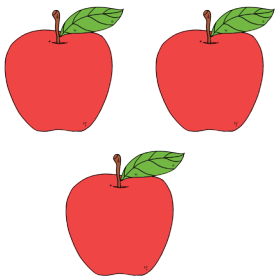
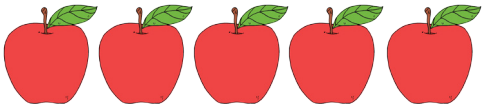 5 – 1=	•	•	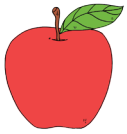

© 2020 Edkonnect